UDAYA PUBLIC SCHOOL

SECOND ASSESSMENT **MM:30**

2024-25

Class - Nursery

Subject - Maths

DATE - .....

STUDENT'S NAME - .....

(1)

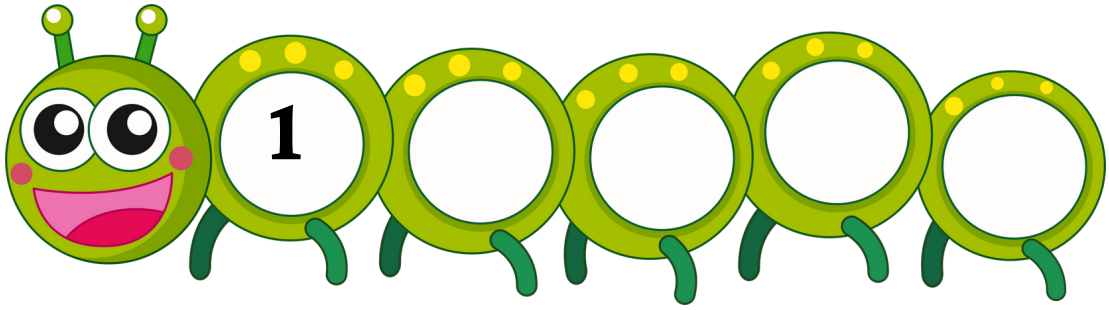

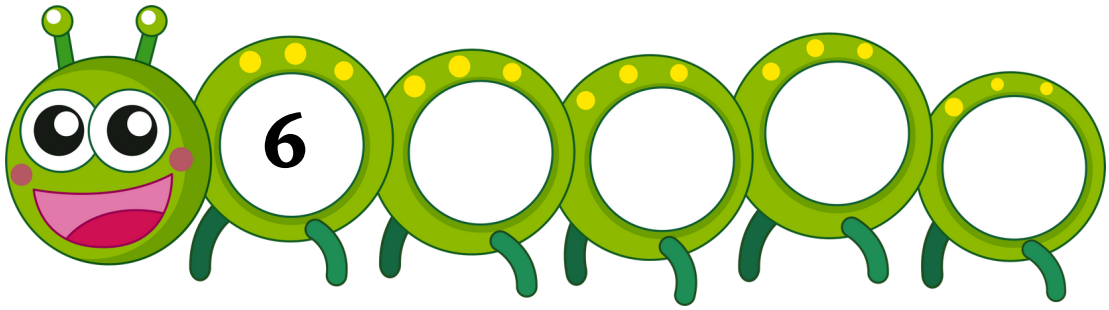

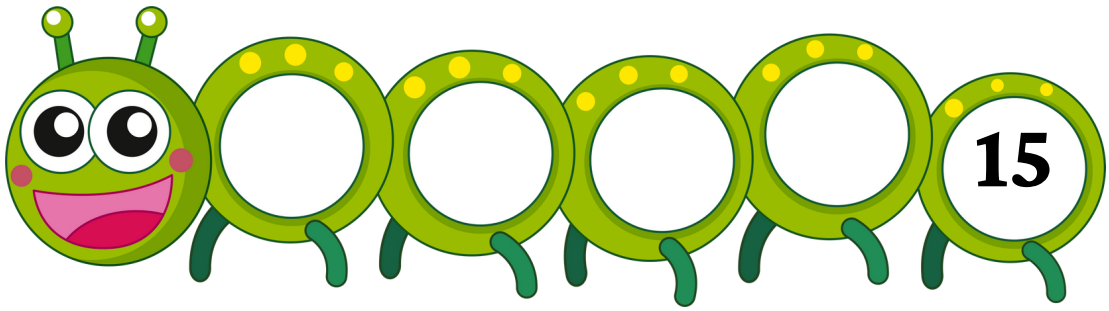

Complete the sequence . (12)

(2)

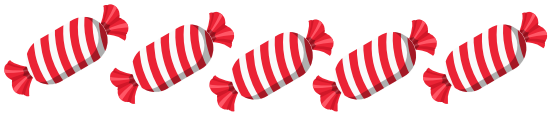

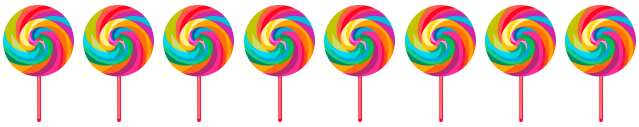

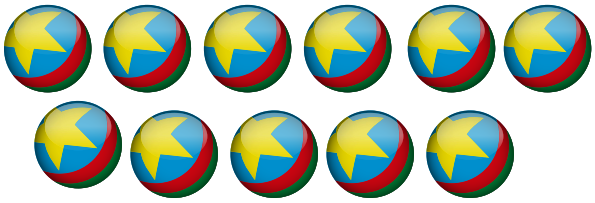

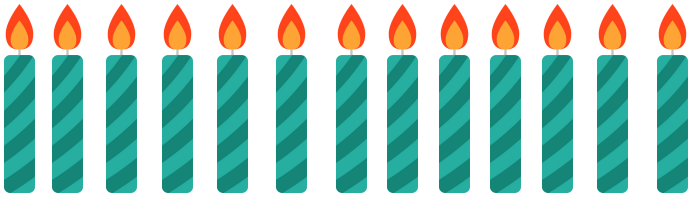

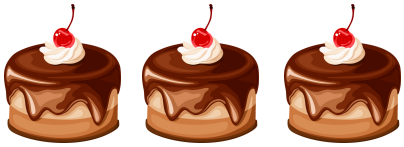

Count & Write . (5)

(3) Circle the picture that has less. (4)

(i)

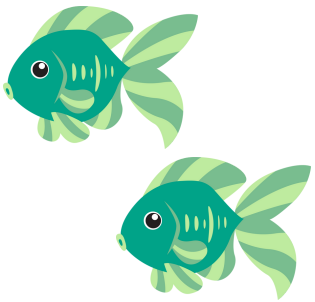

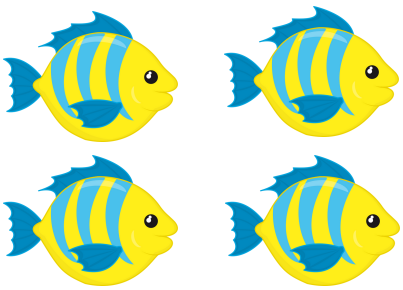

(ii)

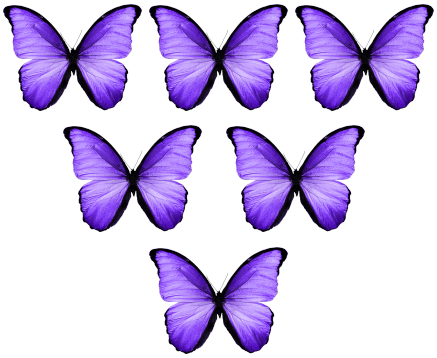

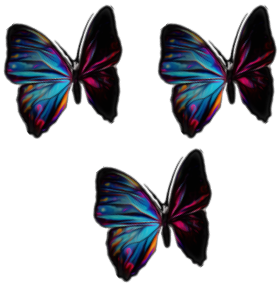

(4) Circle the taller picture .

(5)

(i)

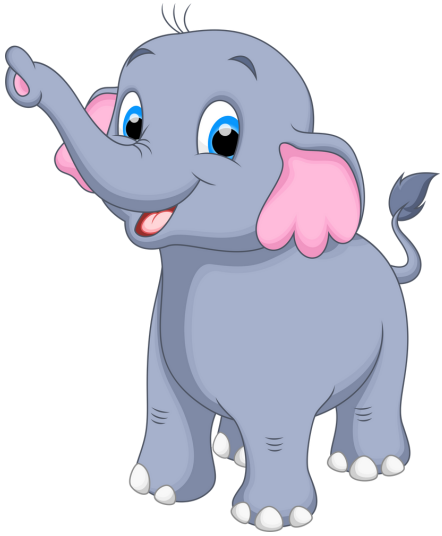

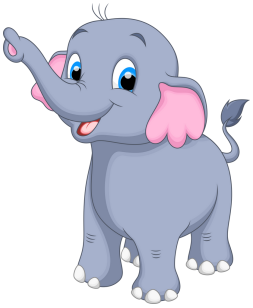

(ii)

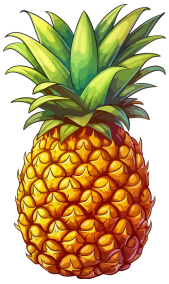

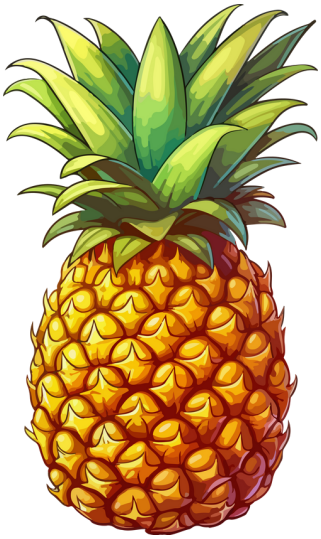

(5) Draw & Colour a triangle & a circle shapes . **(2)**

(6)

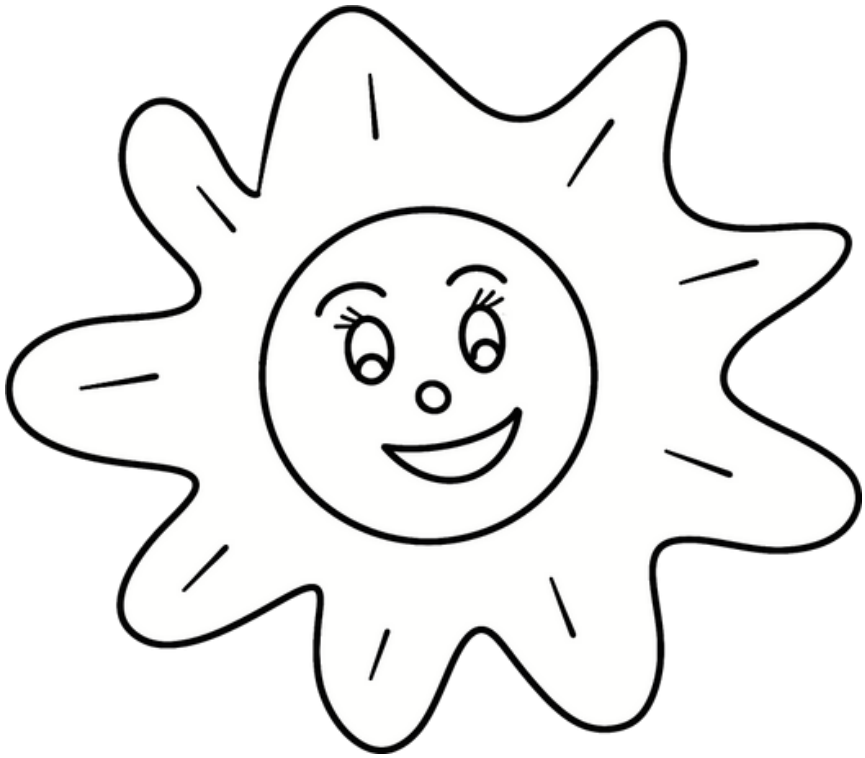

Colour it. **(2)**