UDAYA PUBLIC SCHOOL

SECOND ASSESSMENT

2024-25 **MM:30**

Class - LKG

Subject - Maths

DATE - .....

STUDENT'S NAME - .....

(1)

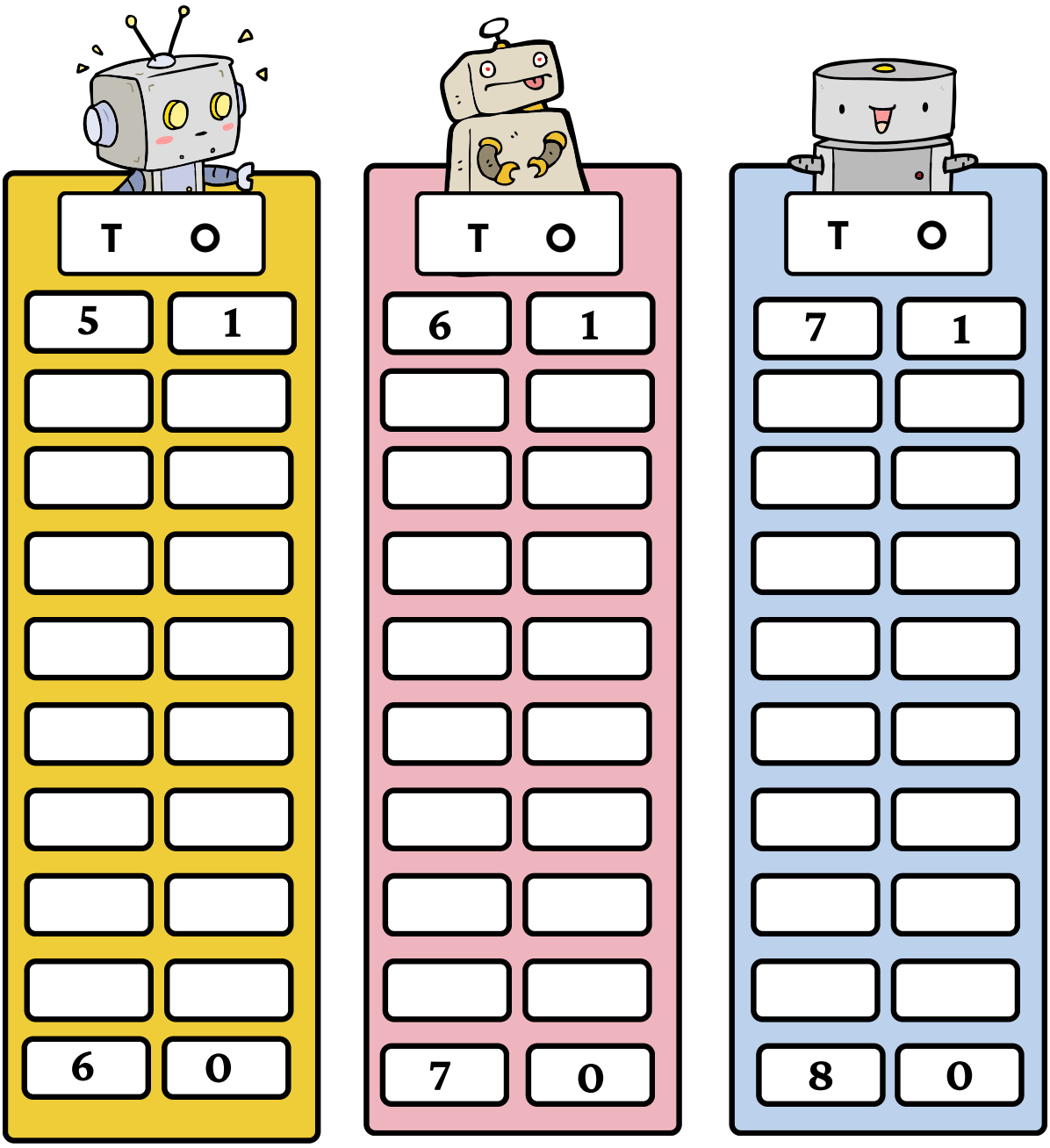

Write the missing numbers . **(12)**

(2) What comes between . (2)

(i) 5 ☐ 7

(ii) 16 ☐ 18

(iii) 22 ☐ 24

(iv) 36 ☐ 38

(3) What comes before . (2)

(i) ☐ 9

(ii) ☐ 13

(iii) ☐ 25

(iv) ☐ 34

(4) Picture Addition. (5)

(1) 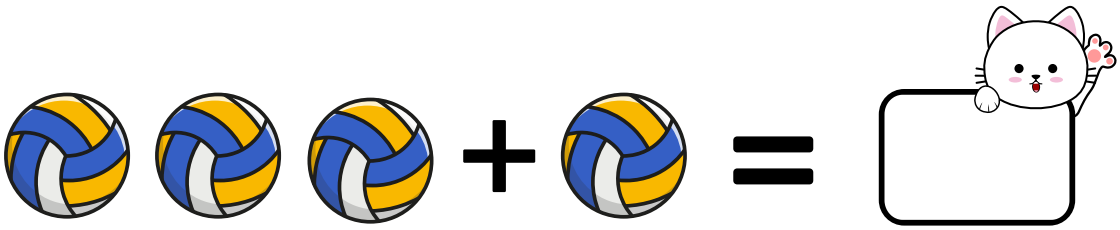

(2) 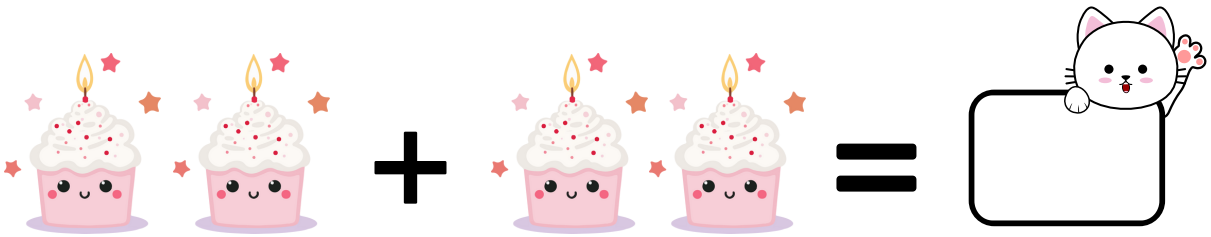

(3) 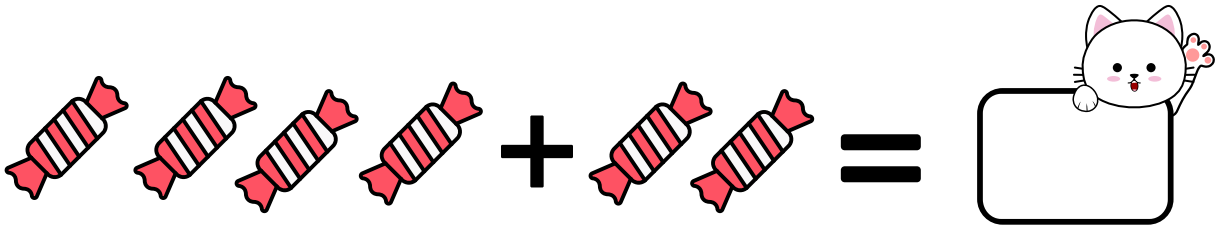

(4) 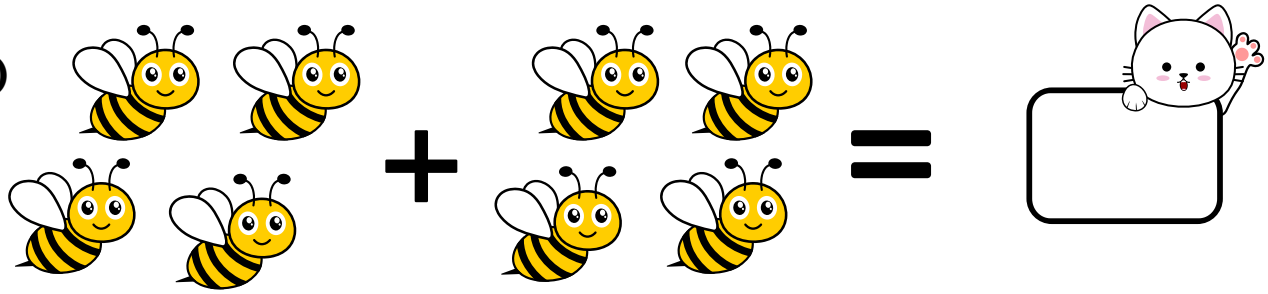

(5) 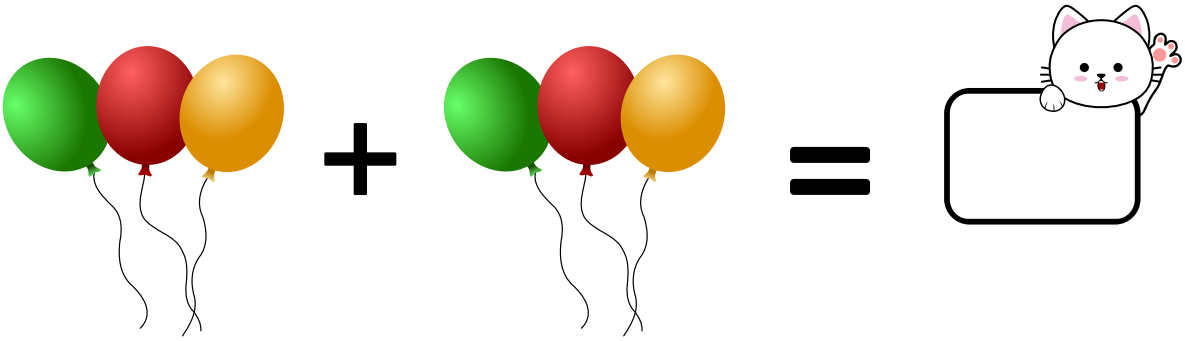

(5) Number Names . **(5)**

18 = _____

14 = _____

11 = _____

20 = _____

15 = _____

(6) Count and match. (2)

(1)

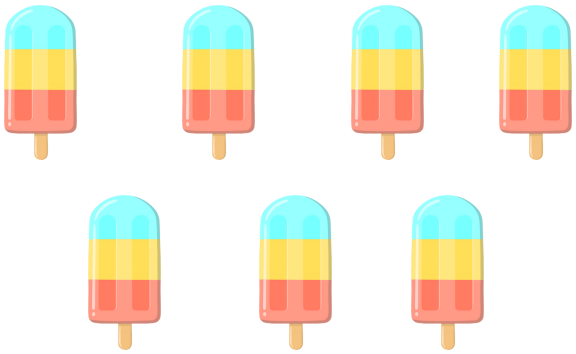

4

(2)

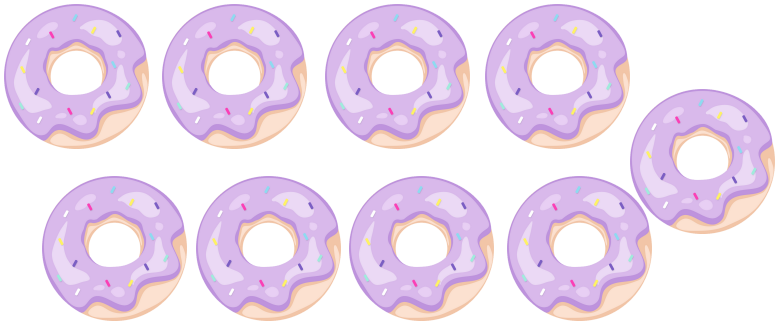

5

(3)

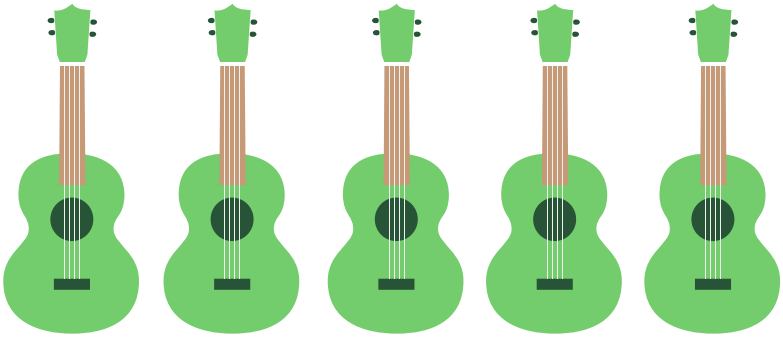

9

(4)

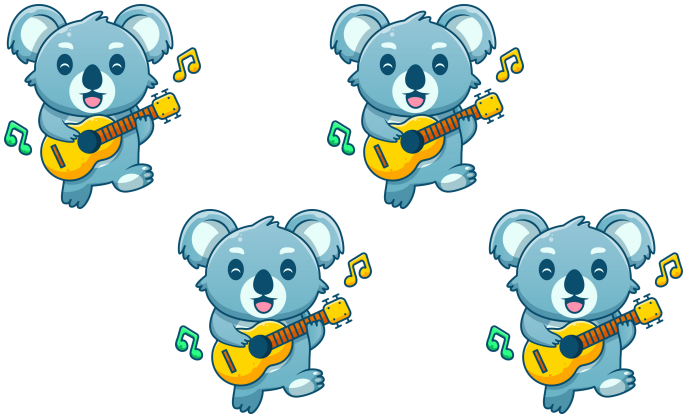

7

(7) Make a boat by using Rectangle , Triangle and Square shapes . (2)